Telling Time To The Nearest 5 Minute

Directions: Draw the hands on the clock to the hour.

Name American egg _____ Date _____

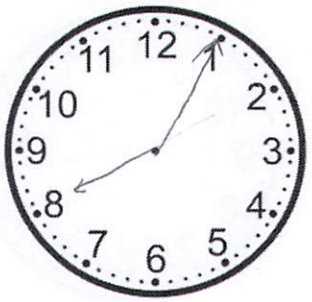

8:05

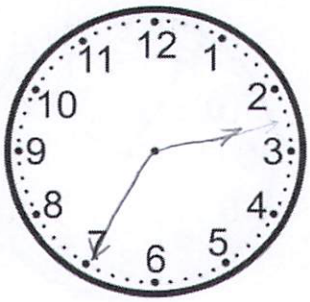

2:35

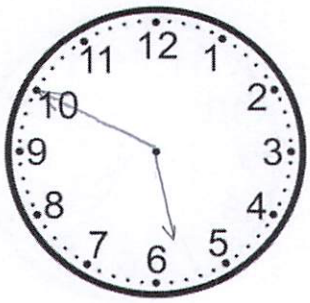

5:50

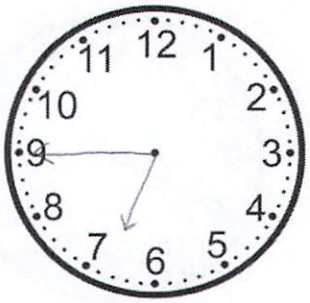

6:45

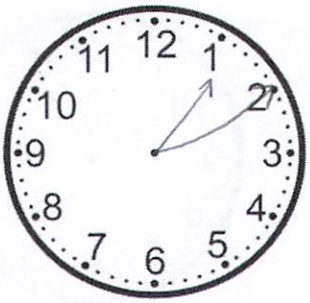

1:10

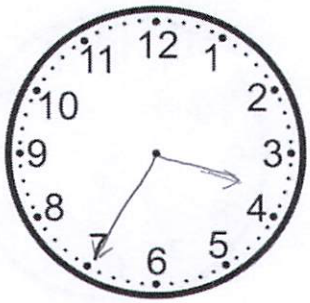

3:35

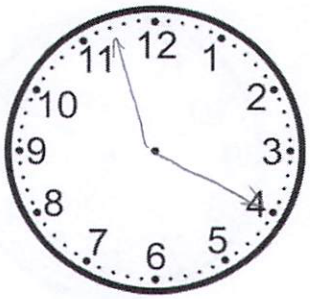

11:20

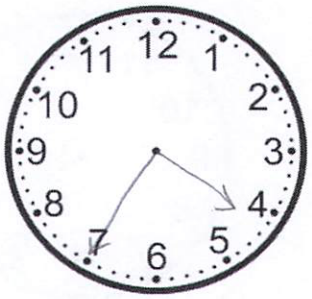

4:35

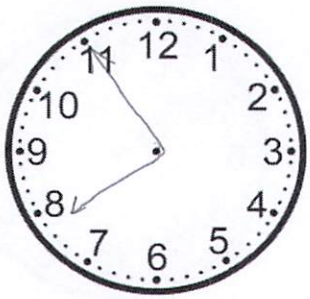

7:55

Telling Time To The Nearest 5 Minute

Directions: Draw the hands on the clock to the hour.

Name American egg _____ Date _____

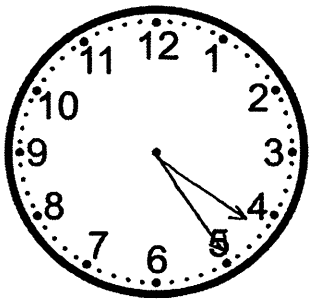

4:25

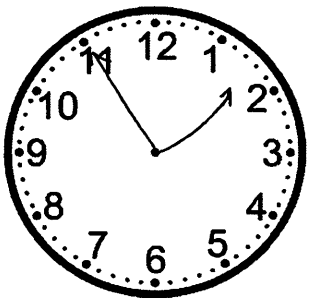

1:55

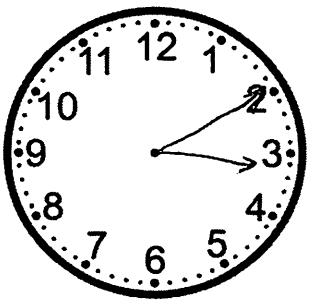

3:10

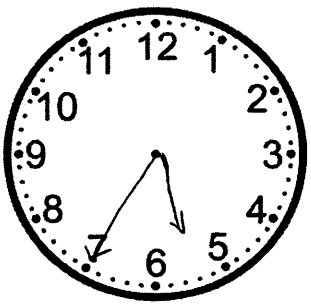

5:35

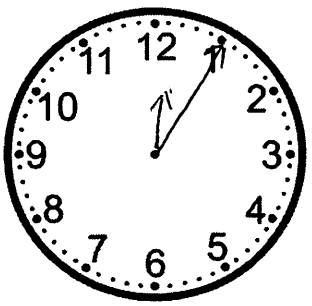

12:05

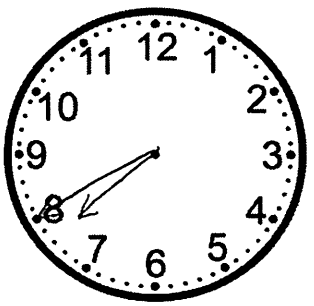

7:40

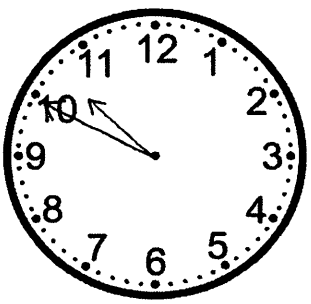

10:50

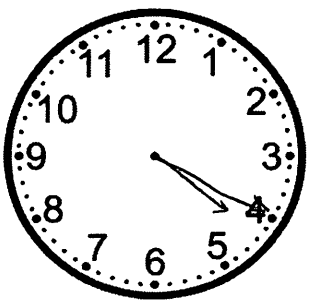

4:20

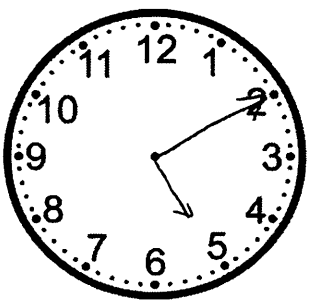

5:10